DOUBLES ADDITION

Write the correct number below each group. Add groups and write the answer.

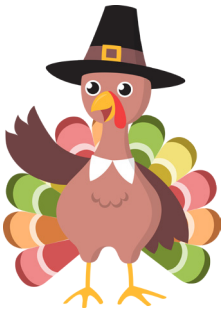

+

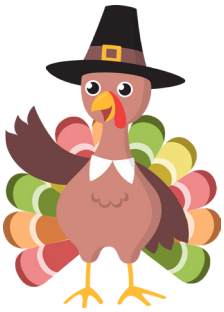

= ☐

_____ _____

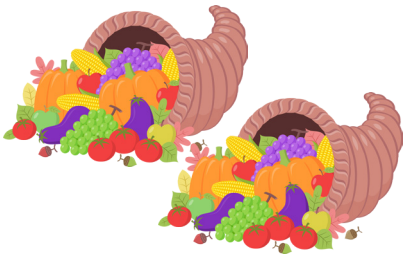

+

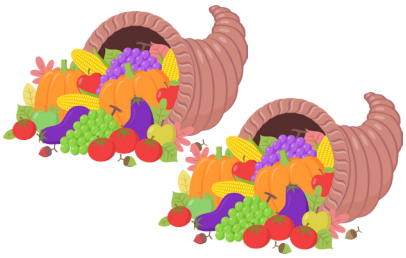

= ☐

_____ _____

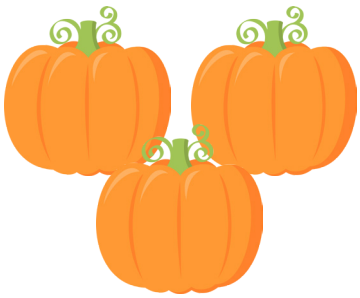

+

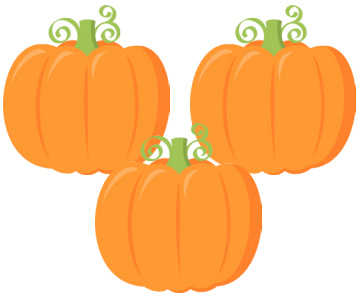

= ☐

_____ _____

DOUBLES ADDITION

Write the correct number below each group. Add groups and write the answer.

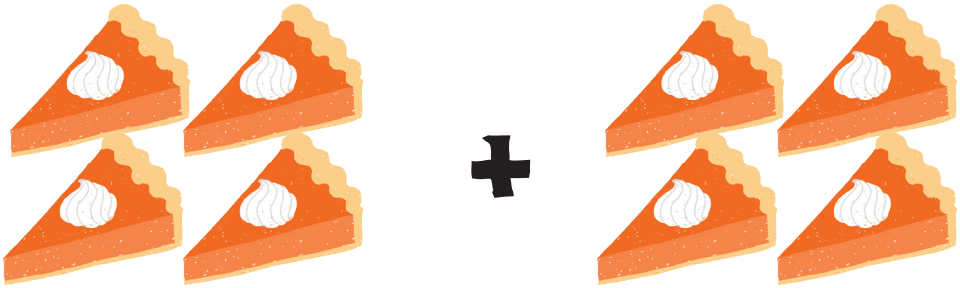

_____ _____

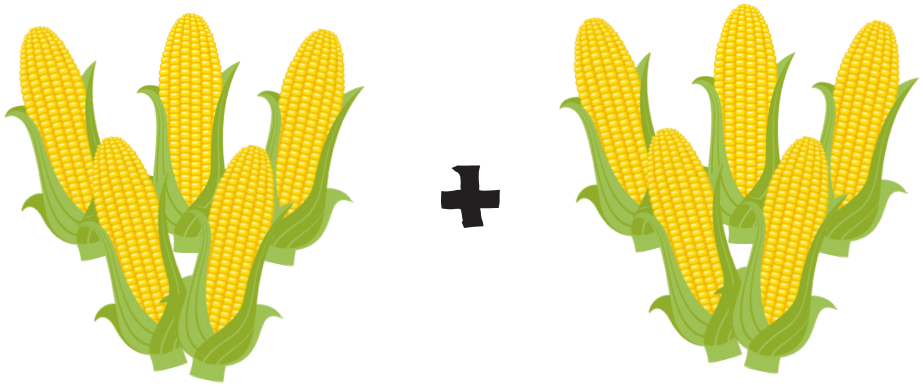

_____ _____

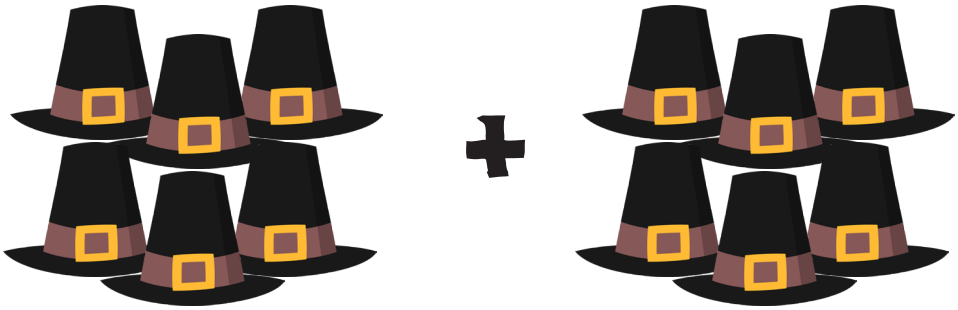

_____ _____

DOUBLES ADDITION

Write the correct number below each group. Add groups and write the answer.

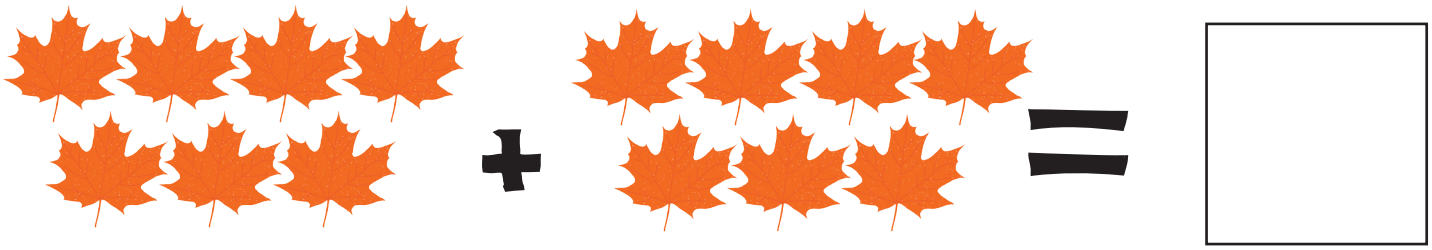

_____ _____

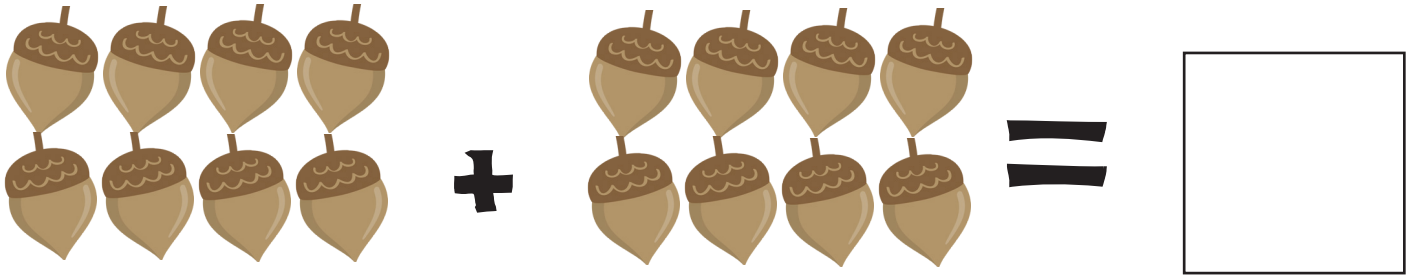

_____ _____

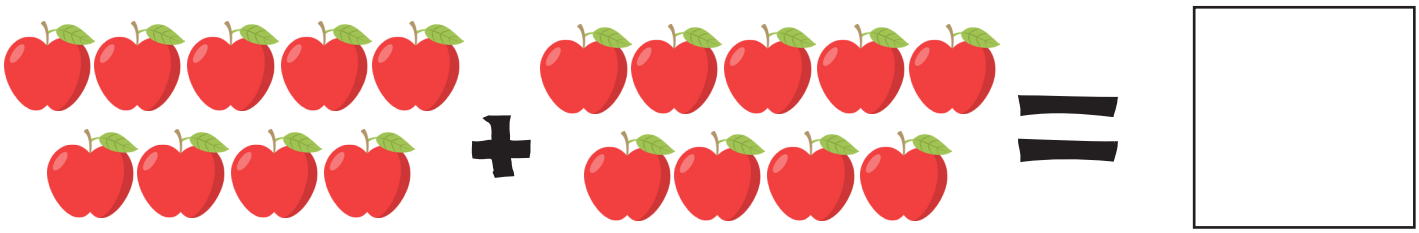

_____ _____